ST. THOMAS KINDERGARTEN, SAHIBABAD
ENGLISH WORKSHEET 3
CLASS – NURSERY

D/P

Worksheets are attached here. You are requested to use one English (4 lines) notebook for helping your child to complete the given worksheets.

Name- _____ Section- ___

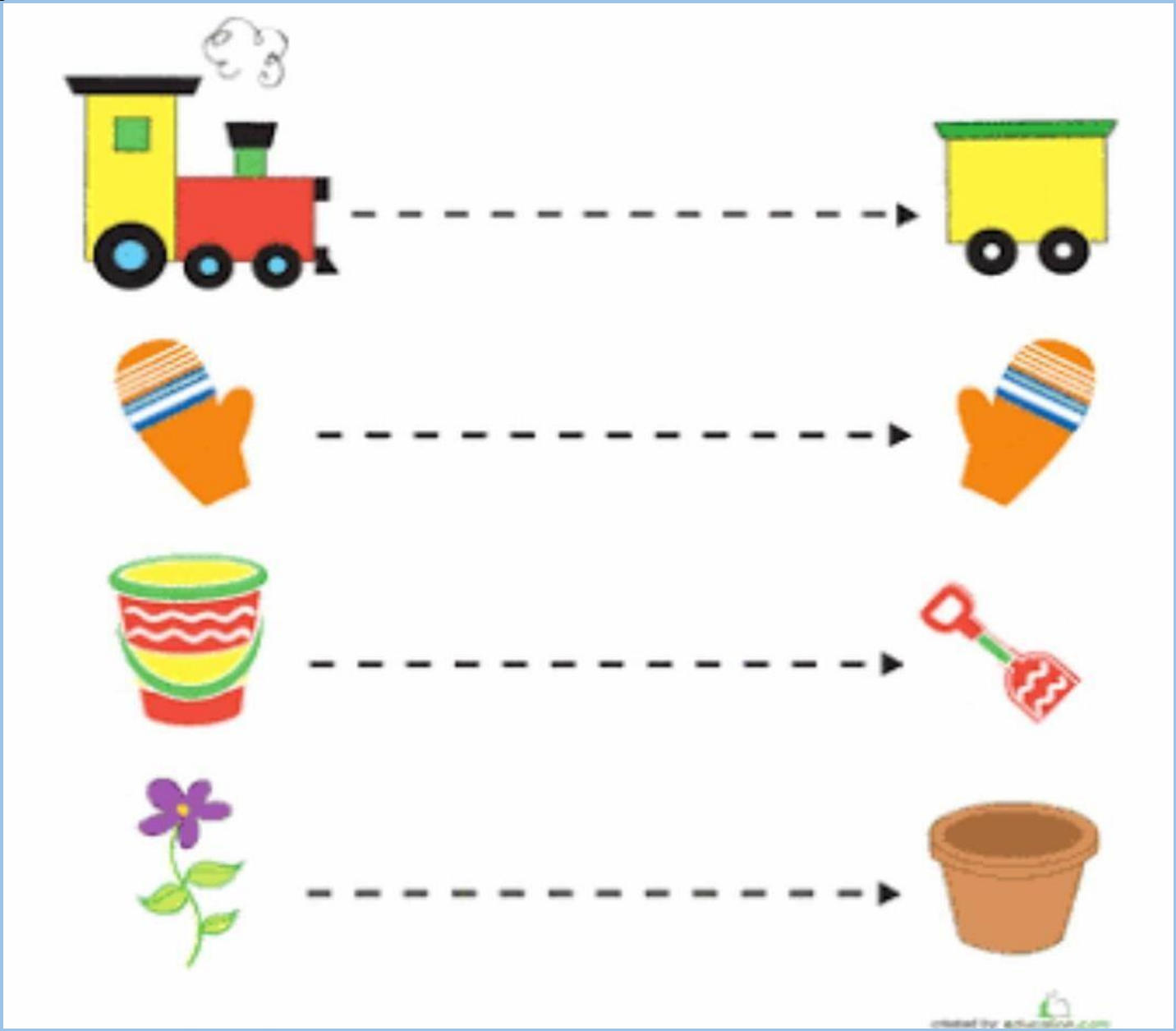

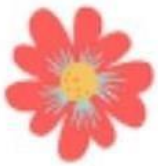

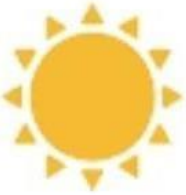

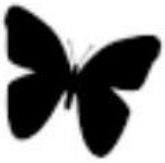

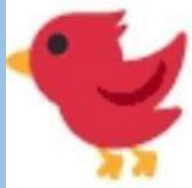

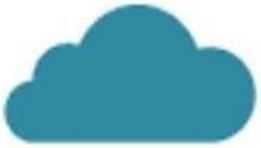

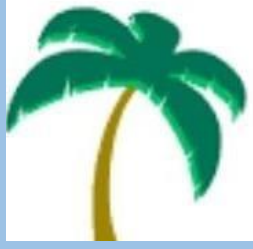

Instructions:- Let us learn sleeping lines. Write one page sleeping lines in your notebook.

WORKSHEET 4

Name- _____ Section-___

Instructions:- Write one page sleeping lines in your English notebook.

WORKSHEET 5

Name- _____ Section- ___

Instructions: Now let us revise sleeping and standing lines. Write one page standing lines and one page sleeping lines in your English notebook.

ST. THOMAS KINDERGARTEN, SAHIBABAD
MATHS WORKSHEET 3
CLASS – NURSERY

D/P

Worksheets are attached here. You are requested to use one maths (small square box) notebook for helping your child to complete the given worksheets.

Name- _____ Section- ___

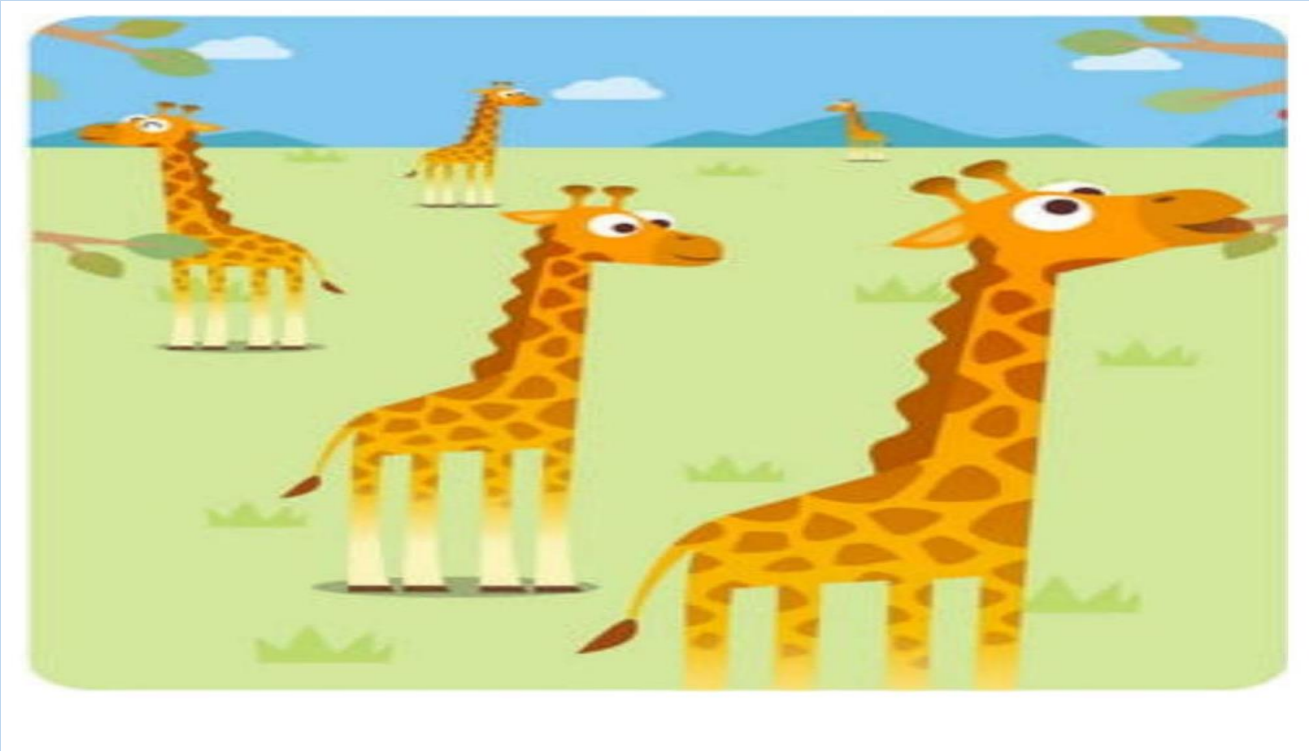

Tick the giraffe which is farthest.

Tick the boat which is nearest.

Circle the person who is standing far and tick the person who is standing near.

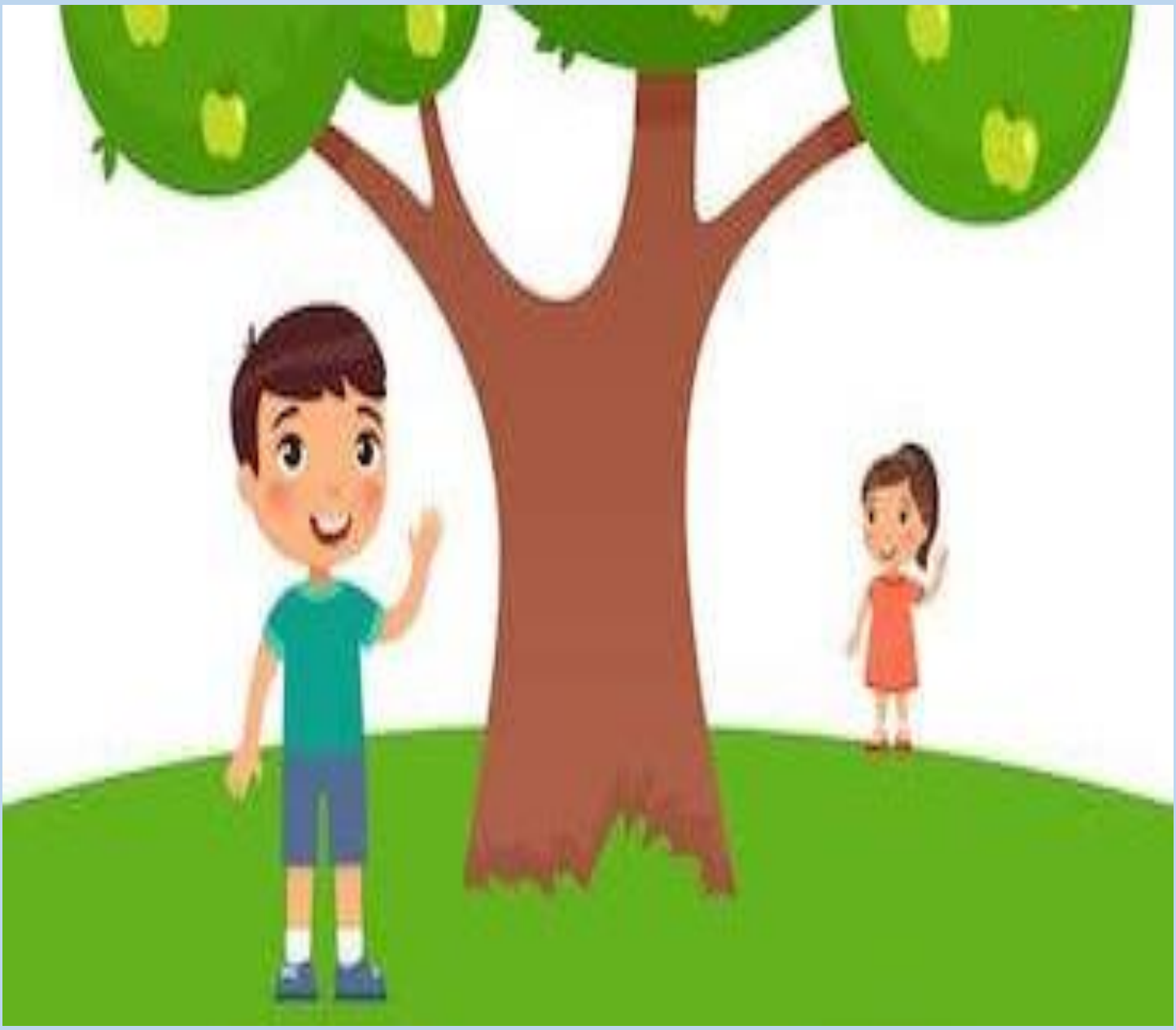

Colour the animal which is very close to the tree.

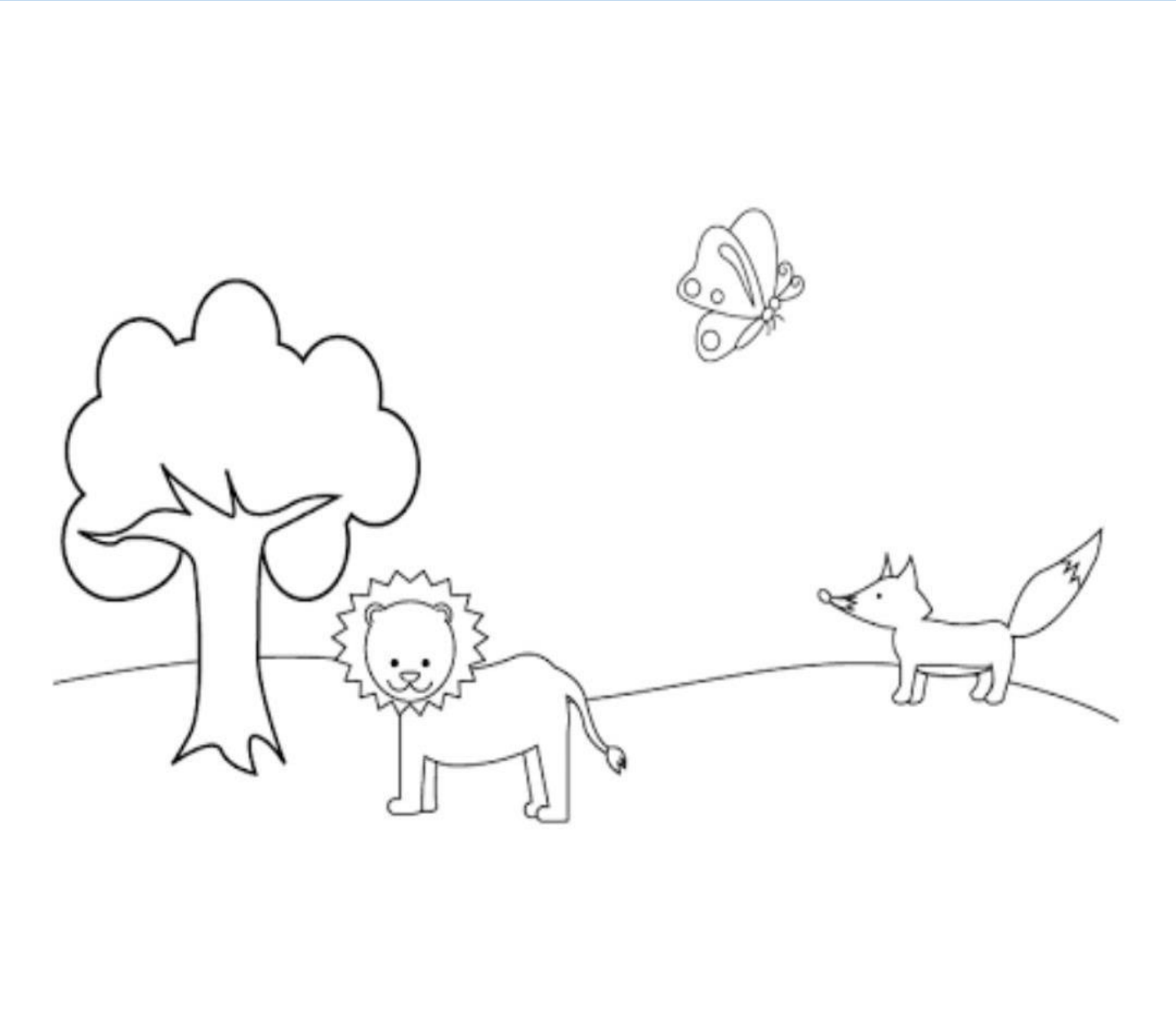

WORKSHEET 4

Name- _____ Section- ___

Tick the hen which is outside and circle the hen which is inside.

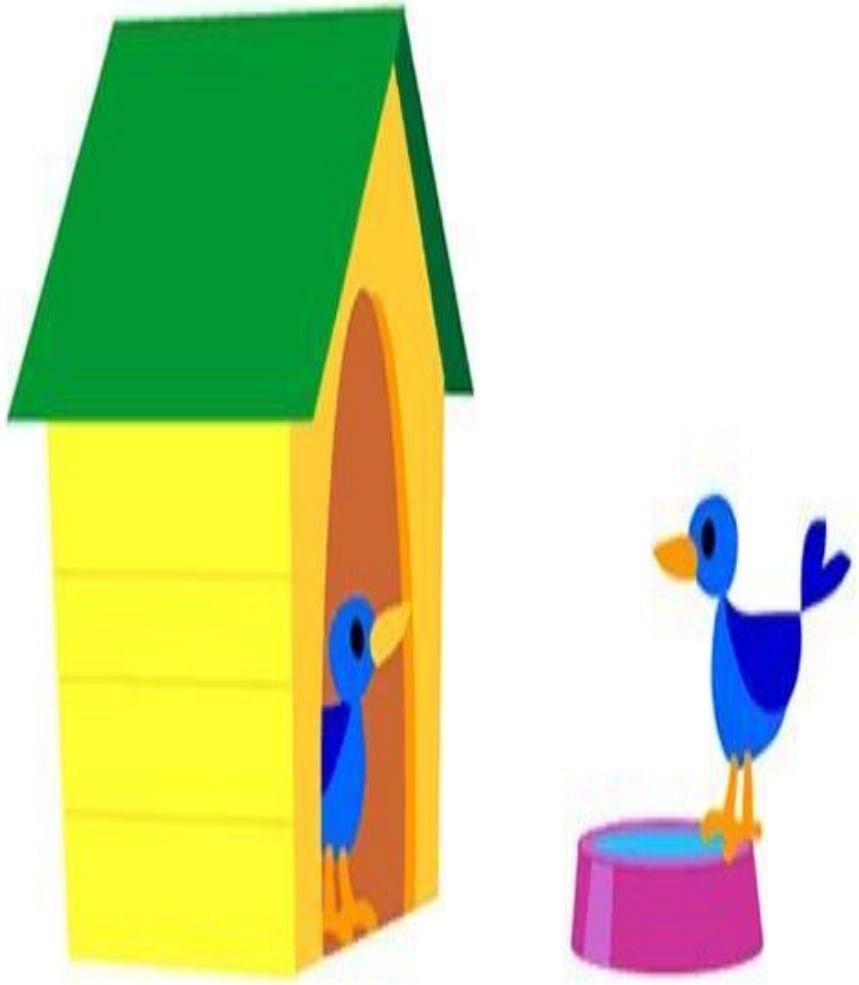

Tick the object which is inside.

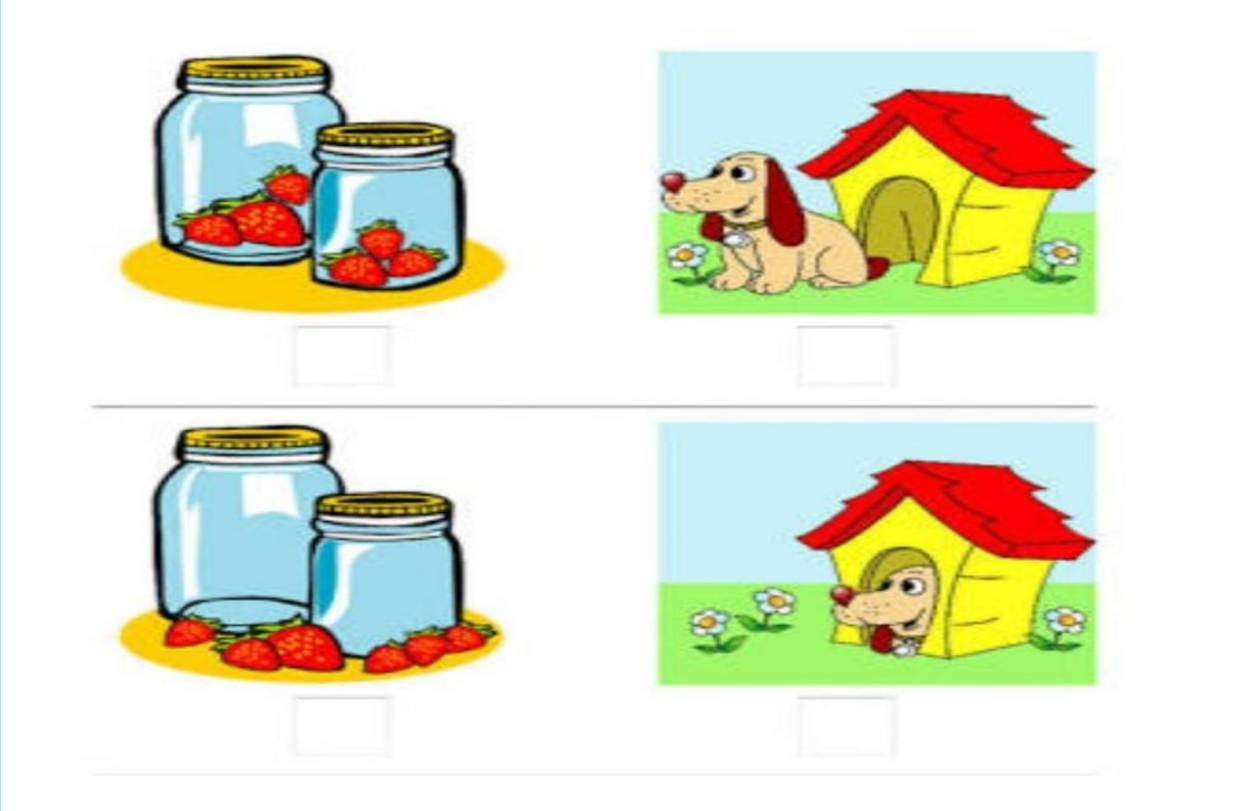

Tick the object which is outside.

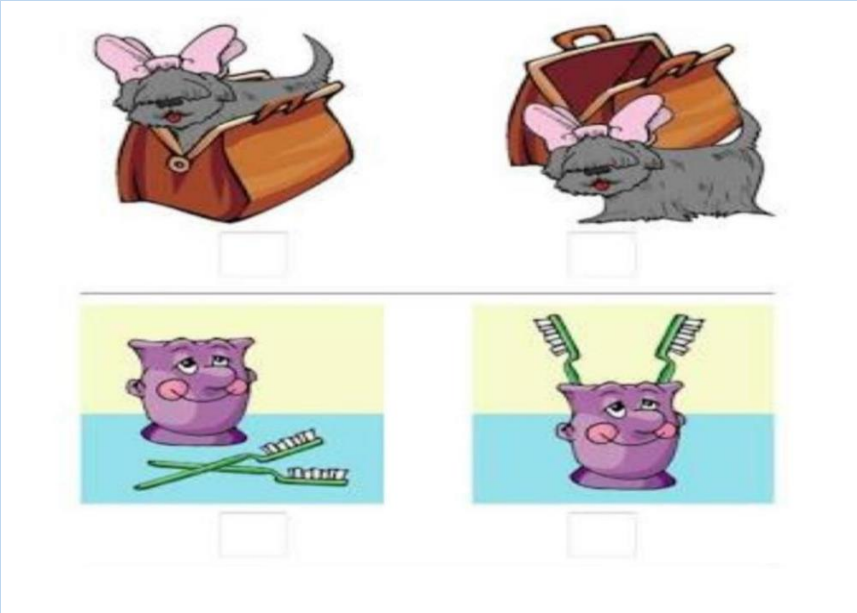

WORKSHEET 5

Name- _____ Section- ___

Let us learn the different shapes. With the help of your parents, you can draw these shapes in your maths notebook and colour them as shown & learn them.

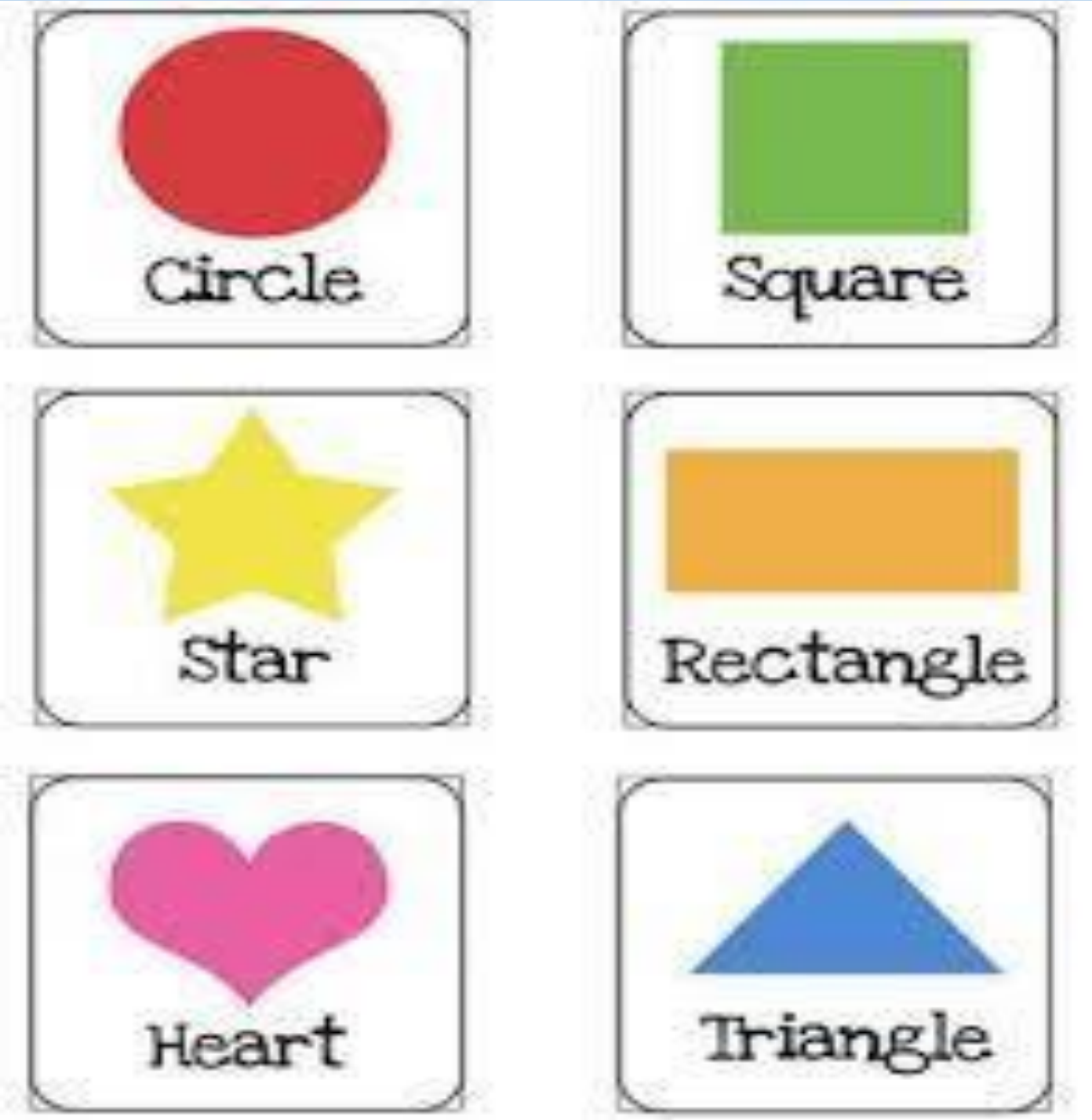

Match the similar shapes.

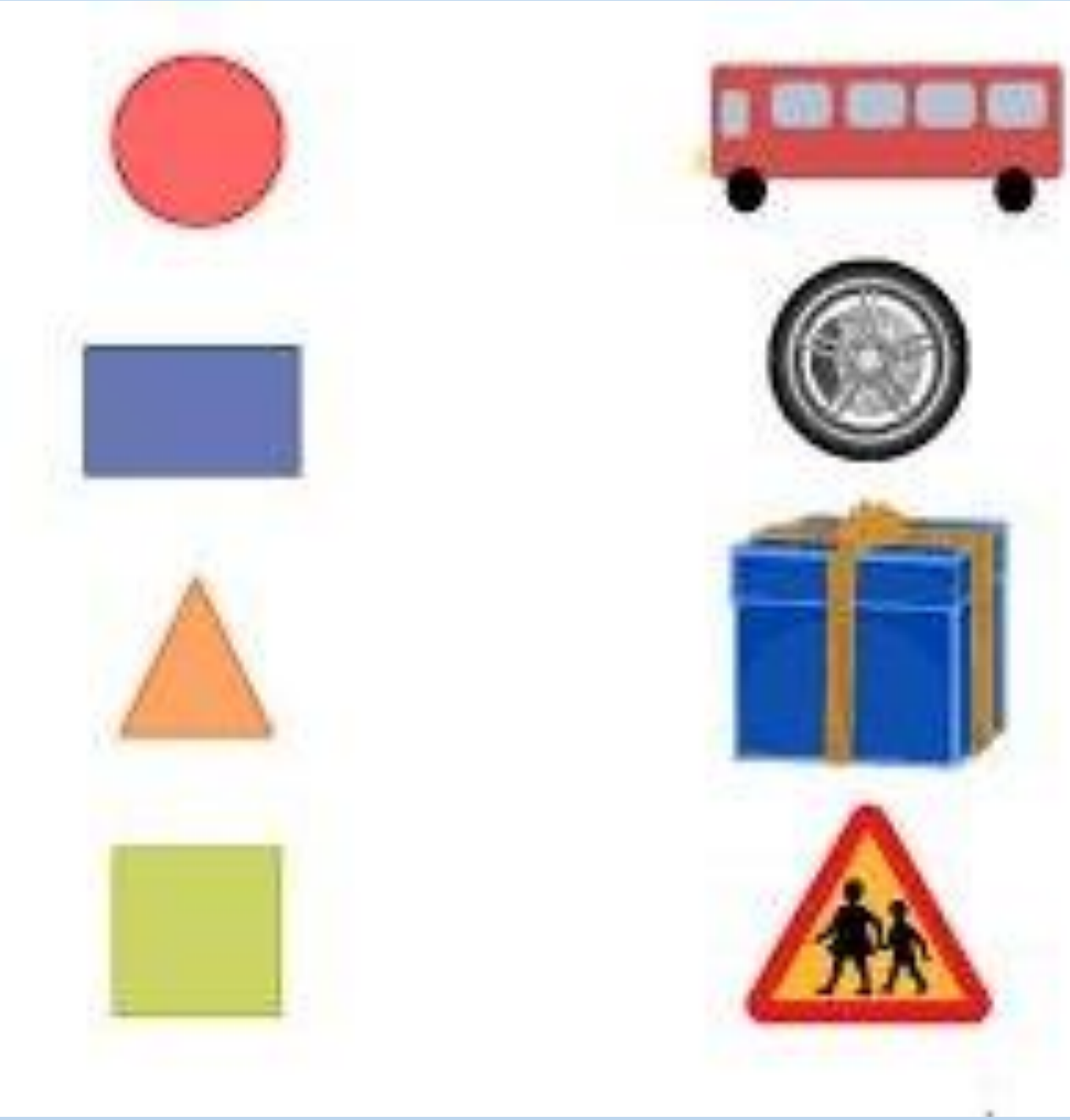

Match and colour the similar shapes with same colour.

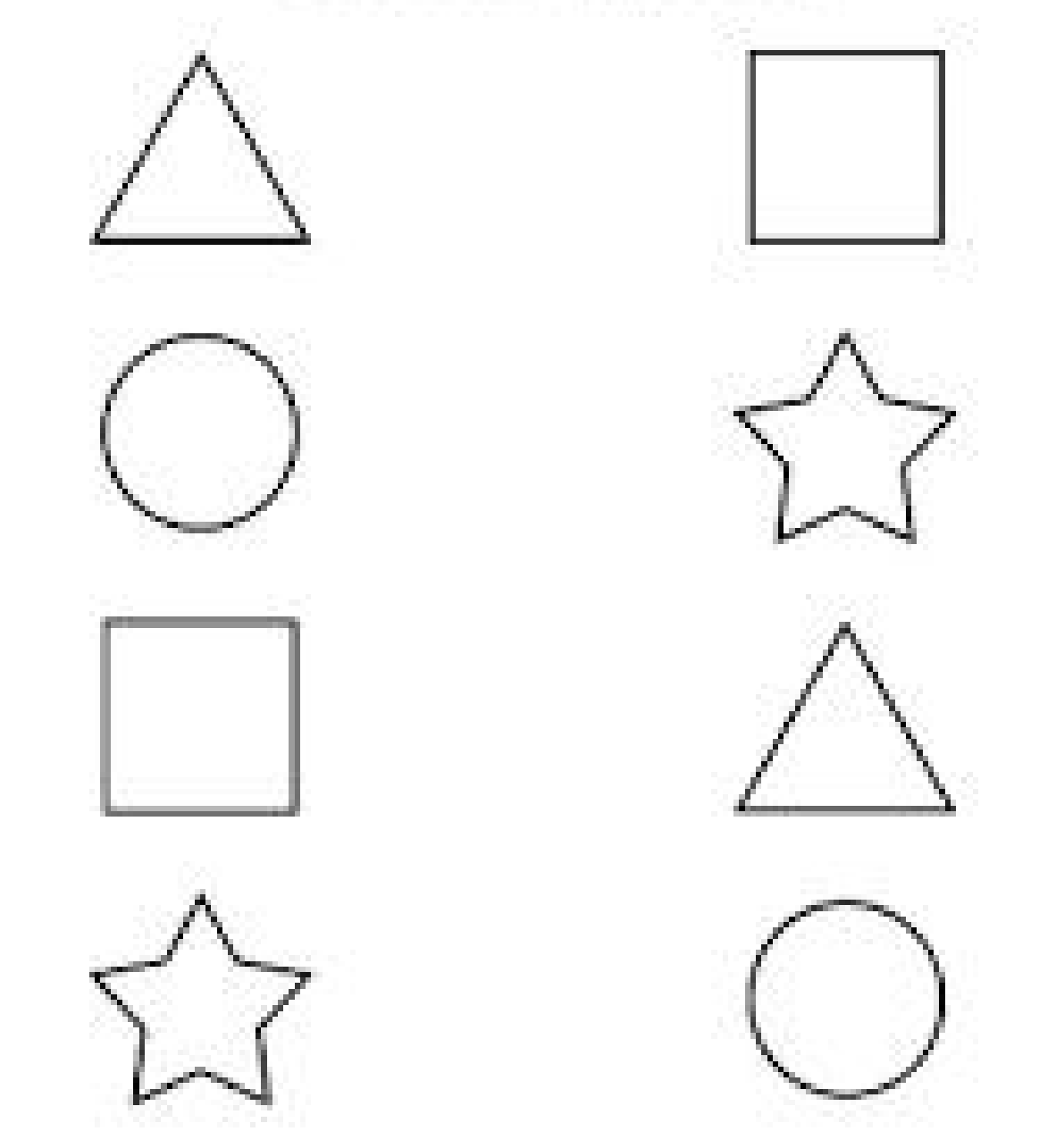